Name _____ Class _____ Date _____

Practice 10-5

Volumes of Prisms and Cylinders

Find the volume of each cylinder to the nearest tenth.

1. 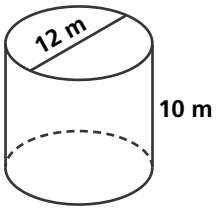

2. 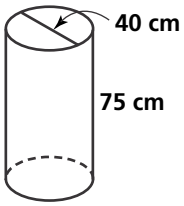

3. 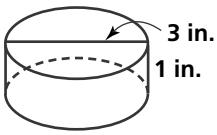

4. 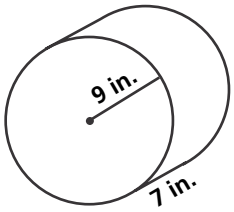

5. 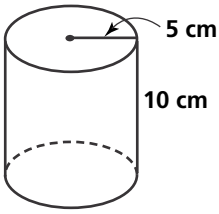

6. 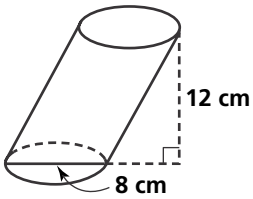

Find the volume of each prism to the nearest whole number.

7. 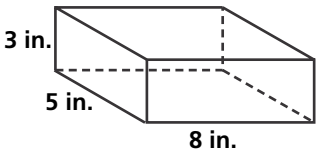

8. 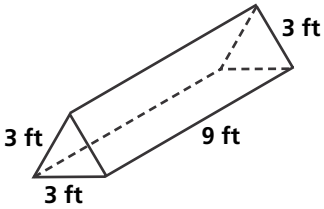

9. 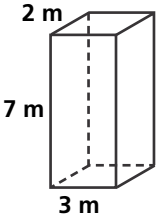

10. 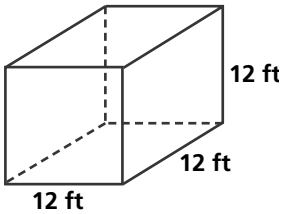

11. 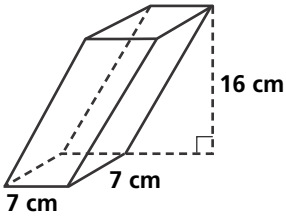

12. 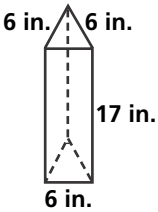

Find the volume of each composite figure to the nearest whole number.

13. 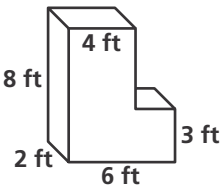

14. 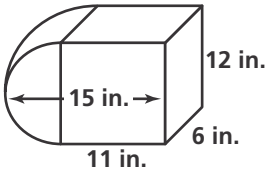

15. 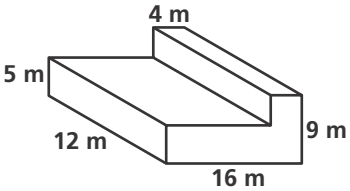

© Pearson Education, Inc. All rights reserved.